Worksheets to print out from sofatutor.com

Counting to 100 (by ones)

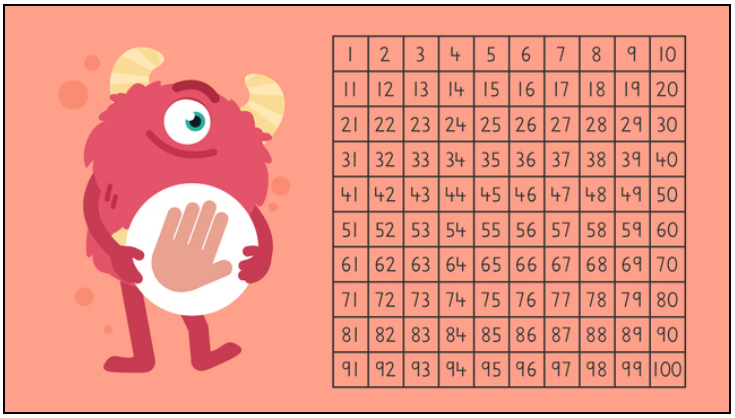

1	2	3	4	5	6	7	8	9	10
11	12	13	14	15	16	17	18	19	20
21	22	23	24	25	26	27	28	29	30
31	32	33	34	35	36	37	38	39	40
41	42	43	44	45	46	47	48	49	50
51	52	53	54	55	56	57	58	59	60
61	62	63	64	65	66	67	68	69	70
71	72	73	74	75	76	77	78	79	80
81	82	83	84	85	86	87	88	89	90
91	92	93	94	95	96	97	98	99	100

1. **What number comes next?**
2. Which number comes next?
3. Count to determine which number comes next.
4. Which number comes next?
5. Count to find out what number comes next.
6. Count backwards to determine which number comes before 100.

\+ with many hints, answer keys, and solution approaches for all tasks

The complete package, **including all tasks, hints, solutions, and solution approaches**, is available to all subscribers of sofatutor.com

© 2023 sofatutor GmbH, Berlin, Germany. All rights reserved. V26044

What number comes next?

Place the correct number in the blank.

1	2	3	4	5	6	7	8	9	10
11	12	13	14	15	16	17	18	19	20
21	22	23	24	25	26	27	28	29	30

15 10 8

6, 7, 8, 9, _____

© 2023 sofatutor GmbH, Berlin, Germany. All rights reserved. V26044 | E57661

sofatutor.com

Our hints for the tasks

1 from 6

What number comes next?

1. Hint

1	2	3	4	5	6	7	8	9	10
11	12	13	14	15	16	17	18	19	20
21	22	23	24	25	26	27	28	29	30
31	32	33	34	35	36	37	38	39	40
41	42	43	44	45	46	47	48	49	50
51	52	53	54	55	56	57	58	59	60
61	62	63	64	65	66	67	68	69	70
71	72	73	74	75	76	77	78	79	80
81	82	83	84	85	86	87	88	89	90
91	92	93	94	95	96	97	98	99	100

Use the 100 chart to help you determine which number come next.

2. Hint

Look at the highlighted number, 9. What number comes after 9?

© 2023 sofatutor GmbH, Berlin, Germany. All rights reserved. V26044

Solutions and solution approaches for the tasks

1 from 6

What number comes next?

Answer key: 10

6, 7, 8, 9, **10**

Find the number 6 on the 100 chart. Then, count 6, 7, 8, 9.// Finally, you can see 10 comes next.

© 2023 sofatutor GmbH, Berlin, Germany. All rights reserved. V26044