Worksheets to print out from sofatutor.com

Comparing Special Quadrilaterals—Let's Practice!

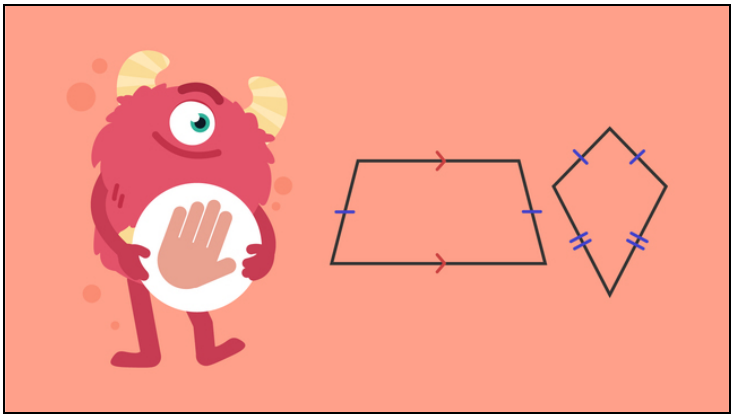

1. **What are some attributes of a trapezoid?**
2. What are some attributes of a parallelogram?
3. What are some attributes of these special quadrilaterals?
4. What attribute do these special quadrilaterals have in common?
5. Compare and contrast a kite and a trapezoid.
6. What common attributes do a rectangle and a square share?

\+ with many hints, answer keys, and solution approaches for all tasks

The complete package, **including all tasks, hints, solutions, and solution approaches**, is available to all subscribers of sofatutor.com

© 2023 sofatutor GmbH, Berlin, Germany. All rights reserved. V25908

What are some attributes of a trapezoid?

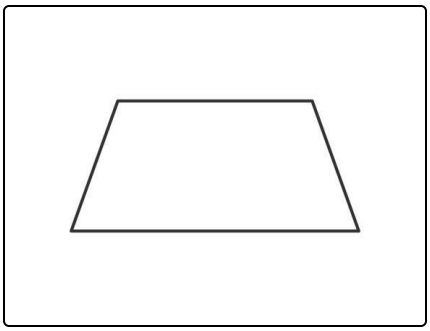

Fill in the attributes.

sides | equal | length | 4

1. A **trapezoid** has _____1 sides.
2. A **trapezoid** has 1 pair of sides equal in _____2.
3. A **trapezoid** has 1 pair of _____3 parallel.
4. A **trapezoid** has adjacent angles _____4.

© 2023 sofatutor GmbH, Berlin, Germany. All rights reserved. V25908 | E57024

sofatutor.com

Our hints for the tasks

1 from 6

What are some attributes of a trapezoid?

1. Hint

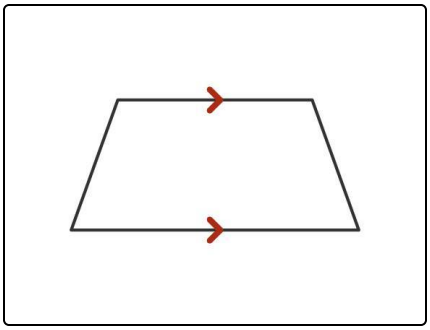

What do you notice about this **pair of sides?**

2. Hint

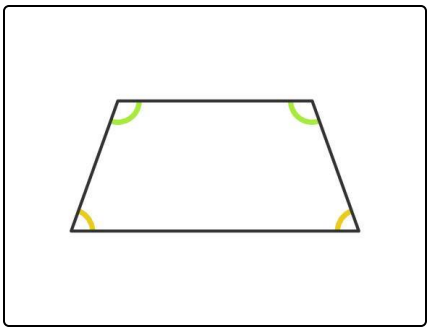

What do you notice about the **adjacent angles?**

© 2023 sofatutor GmbH, Berlin, Germany. All rights reserved. V25908

Solutions and solution approaches for the tasks

1 from 6

What are some attributes of a trapezoid?

Answer key: 1: 4 // 2: length // 3: sides // 4: equal

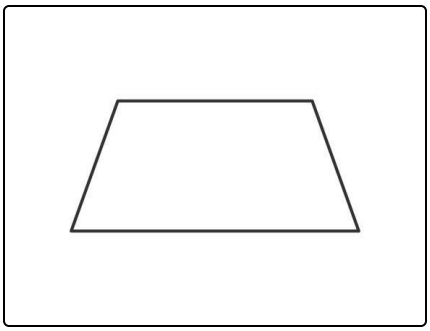

Some attributes of a **trapezoid** are:

- **4** sides
- one pair of sides equal in **length**
- one pair of **sides** parallel
- adjacent angles **equal**

© 2023 sofatutor GmbH, Berlin, Germany. All rights reserved. V25908