Worksheets to print out from sofatutor.com

Make a Number Line to Add — Let's Practice!

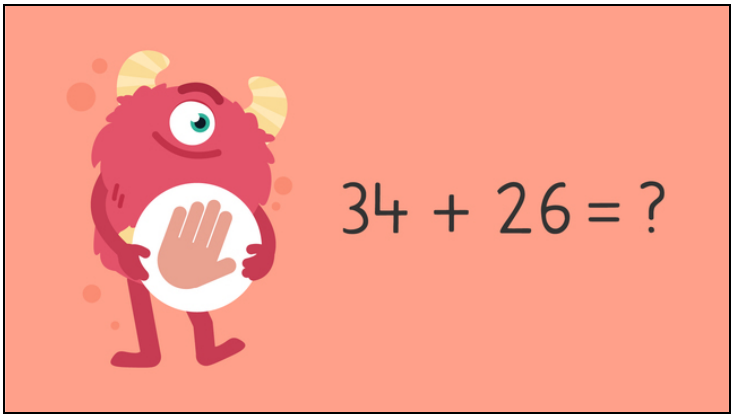

1. **Complete the number line.**
2. Show the steps of using a number line to solve a problem.
3. Show how to add using the number line.
4. Use the number line to add the numbers and find the answer.
5. Use the number line to solve the equation.
6. Create your own number lines to solve.

\+ with many hints, answer keys, and solution approaches for all tasks

The complete package, **including all tasks, hints, solutions, and solution approaches**, is available to all subscribers of sofatutor.com

© 2023 sofatutor GmbH, Berlin, Germany. All rights reserved. V26074

Complete the number line.

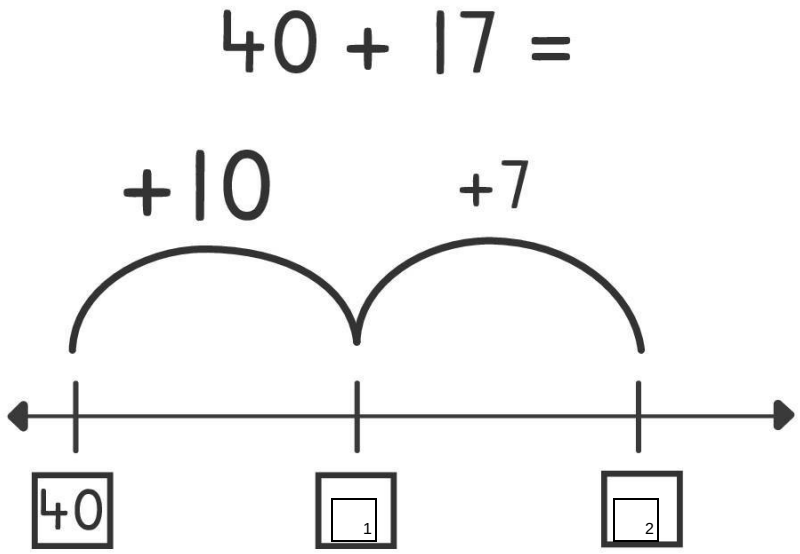

Place the correct numbers to finish adding with a number line.

57 47 50

© 2023 sofatutor GmbH, Berlin, Germany. All rights reserved. V26074 | E56470

Our hints for the tasks

1 from 6

Complete the number line.

1. Hint

Remember, to add the second addend, count forward by small amounts.

2. Hint

Add each number (10 and 7) to fully add 17. Use the number line to guide you.

© 2023 sofatutor GmbH, Berlin, Germany. All rights reserved. V26074

Solutions and solution approaches for the tasks

1 from 6

Complete the number line.

Answer key: 1: 50 // 2: 57

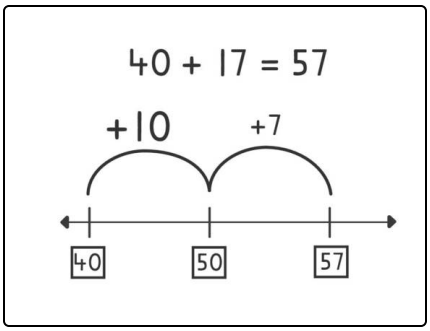

The number line starts with the larger addend (40) on the left. Next, we count forward by small amounts of the second addend: 40 +10 = 50, 50 + 7 = **57**.

The answer to 40 + 17 = **57**

© 2023 sofatutor GmbH, Berlin, Germany. All rights reserved. V26074