Worksheets to print out from sofatutor.com

What is a Pentagon?

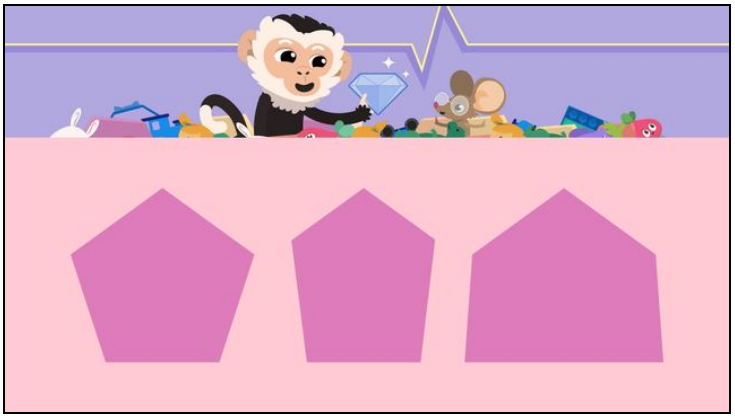

1. **How many pentagons can you see here?**
2. **What are the properties of a pentagon?**
3. **Find the pentagons.**
4. **What could Nico and Nia get?**
5. **Which items are pentagons?**
6. **How many pentagons can you see?**

\+ **with many hints, answer keys, and solution approaches for all tasks**

The complete package, **including all tasks, hints, solutions, and solution approaches**, is available to all subscribers of sofatutor.com

© 2022 sofatutor GmbH, Berlin, Germany. All rights reserved. V25186

How many pentagons can you see here?

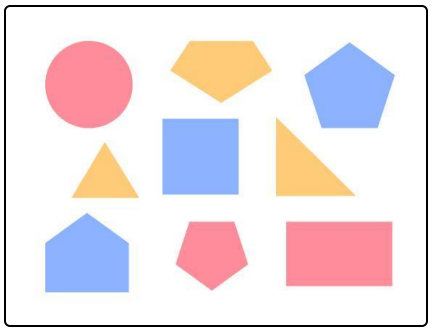

Select the correct number.

Nico and Nia are finding pentagons everywhere now!

They have come across this painting at an art gallery and are wondering how many pentagons are in it?

Can you help them?

- [ ] A: 3
- [ ] B: 4
- [ ] C: 5
- [ ] D: 6

© 2022 sofatutor GmbH, Berlin, Germany. All rights reserved. V25186 | E55657

Our hints for the tasks

1 from 6

How many pentagons can you see here?

1. Hint

Does the shape have **5** sides?

2. Hint

Does the shape have **5** vertices?

3. Hint

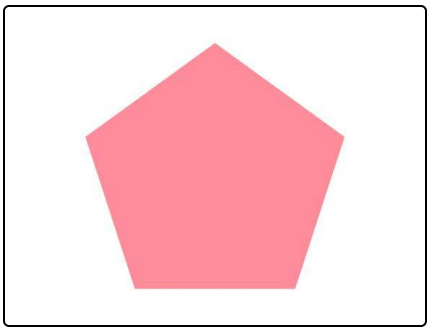

Here is an example of a **pentagon**.

© 2022 sofatutor GmbH, Berlin, Germany. All rights reserved. V25186

Solutions and solution approaches for the tasks

1 from 6

How many pentagons can you see here?

Answer key: B

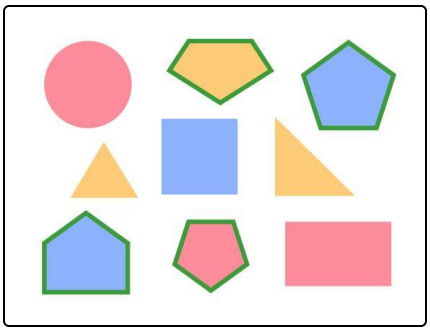

There are **4** pentagons in this picture. Here they are highlighted in green.

They all:

- have **5** sides.
- have **5** vertices.
- are **closed** shapes.

© 2022 sofatutor GmbH, Berlin, Germany. All rights reserved. V25186