Worksheets to print out from sofatutor.com

Half and Quarter Hours

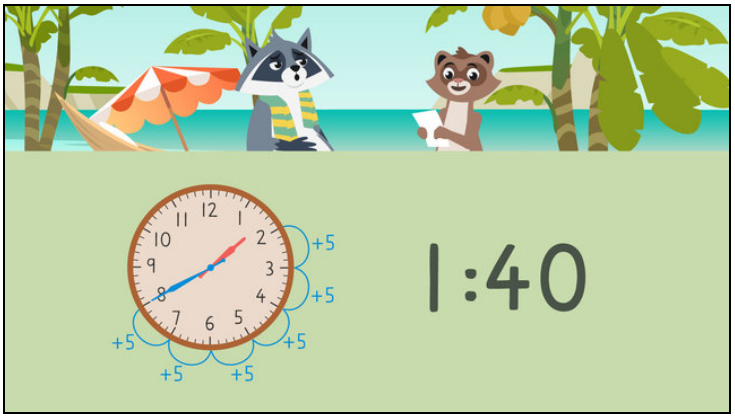

1. **What time can Zuri and Freddie go swimming?**
2. Can you help Freddie and Zuri?
3. When do Freddie and Zuri need to put sun screen on?
4. When do Freddie and Zuri need to drink water?
5. Do Zuri and Freddie have their times correct?
6. Can you find out what time it is when Freddie and Zuri drink water?

\+ with many hints, answer keys, and solution approaches for all tasks

The complete package, **including all tasks, hints, solutions, and solution approaches**, is available to all subscribers of sofatutor.com

© 2022 sofatutor GmbH, Berlin, Germany. All rights reserved. V24880

What time can Zuri and Freddie go swimming?

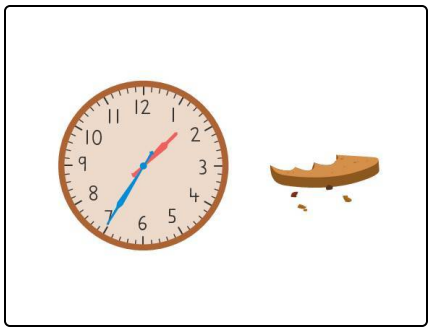

Select the clock that shows half an hour later.

Freddie and Zuri finished their lunch at **1:35**. They know they have to wait **half an hour** before they can go swimming. What time can they go swimming?

A

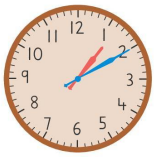

B

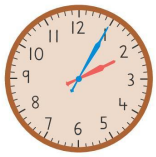

C

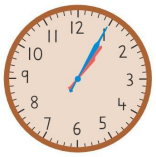

D

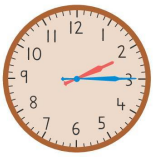

© 2022 sofatutor GmbH, Berlin, Germany. All rights reserved. V24880 | E55645

Our hints for the tasks

1 from 6

What time can Zuri and Freddie go swimming?

1. Hint

Freddie and Zuri finished their lunch at **1:35**. What time will it be **half an hour**, or **30 minutes** after that?

2. Hint

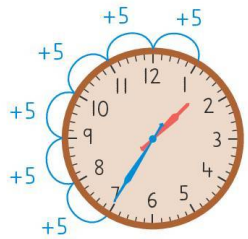

Here are the jumps we can make around the clock to find the time they can swim again.

© 2022 sofatutor GmbH, Berlin, Germany. All rights reserved. V24880

Solutions and solution approaches for the tasks

1 from 6

What time can Zuri and Freddie go swimming?

Answer key: B

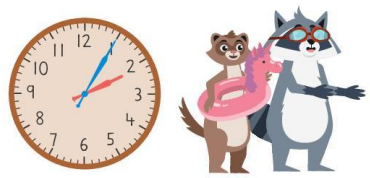

Zuri and Freddie can go swimming again at **2:05**.

If we count by **fives** from **1:35** until we reach **30**, we land on **2:05**.

© 2022 sofatutor GmbH, Berlin, Germany. All rights reserved. V24880