Worksheets to print out from sofatutor.com

Subtraction Word Problems up to Twenty—Let's Practice!

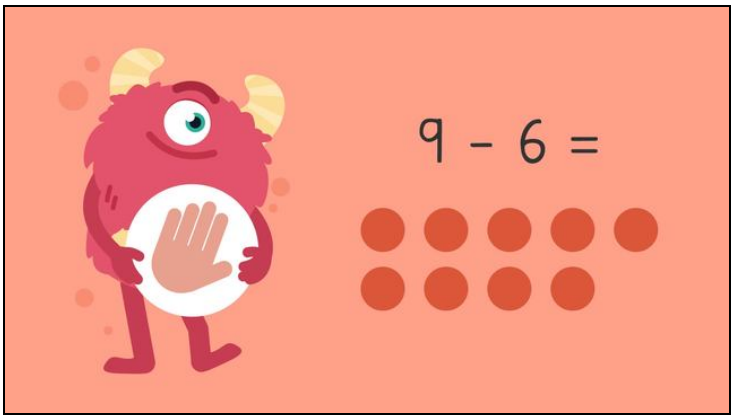

1. **How many cakes does Betty have left?**
2. How many party hats are left?
3. How many toys are left?
4. Can you solve these problems?
5. Solve the subtraction problems.
6. The Rainbow Bakery.

\+ with many hints, answer keys, and solution approaches for all tasks

The complete package, **including all tasks, hints, solutions, and solution approaches**, is available to all subscribers of sofatutor.com

© 2022 sofatutor GmbH, Berlin, Germany. All rights reserved. V26250

How many cakes does Betty have left?

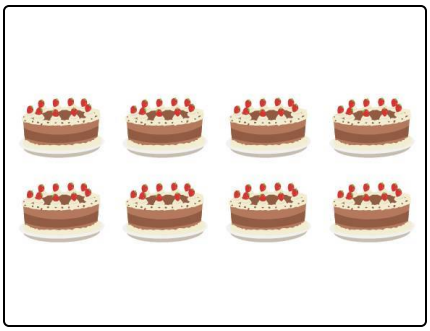

Place the correct answer in the box.

2 4 3 1 5

Betty made **8** cakes for a bake sale.

She sold **5** cakes.

How many cakes does Betty have left? ___

© 2022 sofatutor GmbH, Berlin, Germany. All rights reserved. V26250 | E55471

sofatutor.com

Our hints for the tasks

1 from 6

How many cakes does Betty have left?

1. Hint

Betty started with **8** cakes and sold **5** so we are solving 8 - 5.

2. Hint

How could you use the picture to help you?

3. Hint

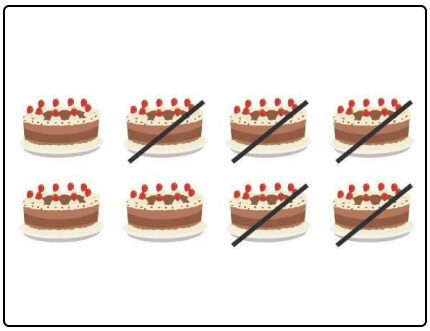

You can cross **5** off like this. How many are left?

© 2022 sofatutor GmbH, Berlin, Germany. All rights reserved. V26250

Solutions and solution approaches for the tasks

1 from 6

How many cakes does Betty have left?

Answer key: 3

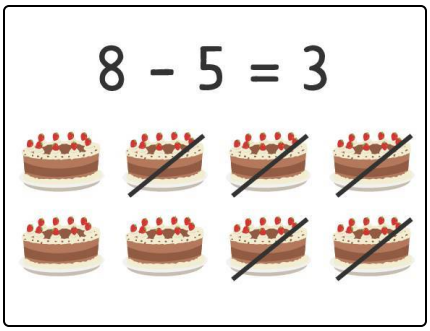

Betty has **3** cakes left.

8 - 5 = 3

© 2022 sofatutor GmbH, Berlin, Germany. All rights reserved. V26250