Worksheets to print out from sofatutor.com

Ordering Numbers Up to 20

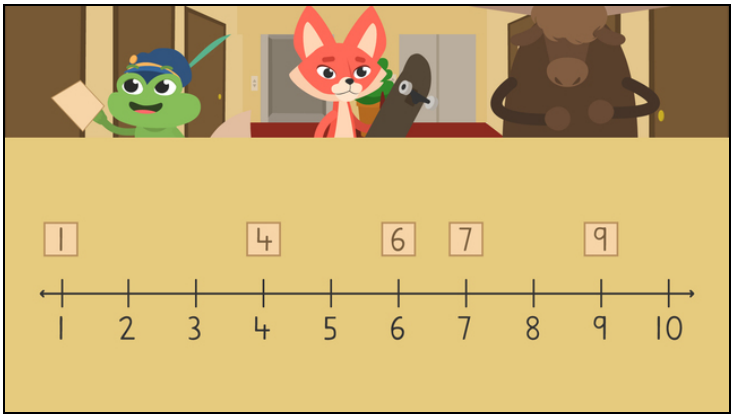

1. **Which numbers have fallen off the doors?**
2. Which of these rows of numbers are in the correct order?
3. Put the numbers back on the doors.
4. Counting to twenty.
5. Missing numbers.
6. Sorting numbers.

\+ with many hints, answer keys, and solution approaches for all tasks

The complete package, **including all tasks, hints, solutions, and solution approaches**, is available to all subscribers of sofatutor.com

© 2022 sofatutor GmbH, Berlin, Germany. All rights reserved. V25435

Which numbers have fallen off the doors?

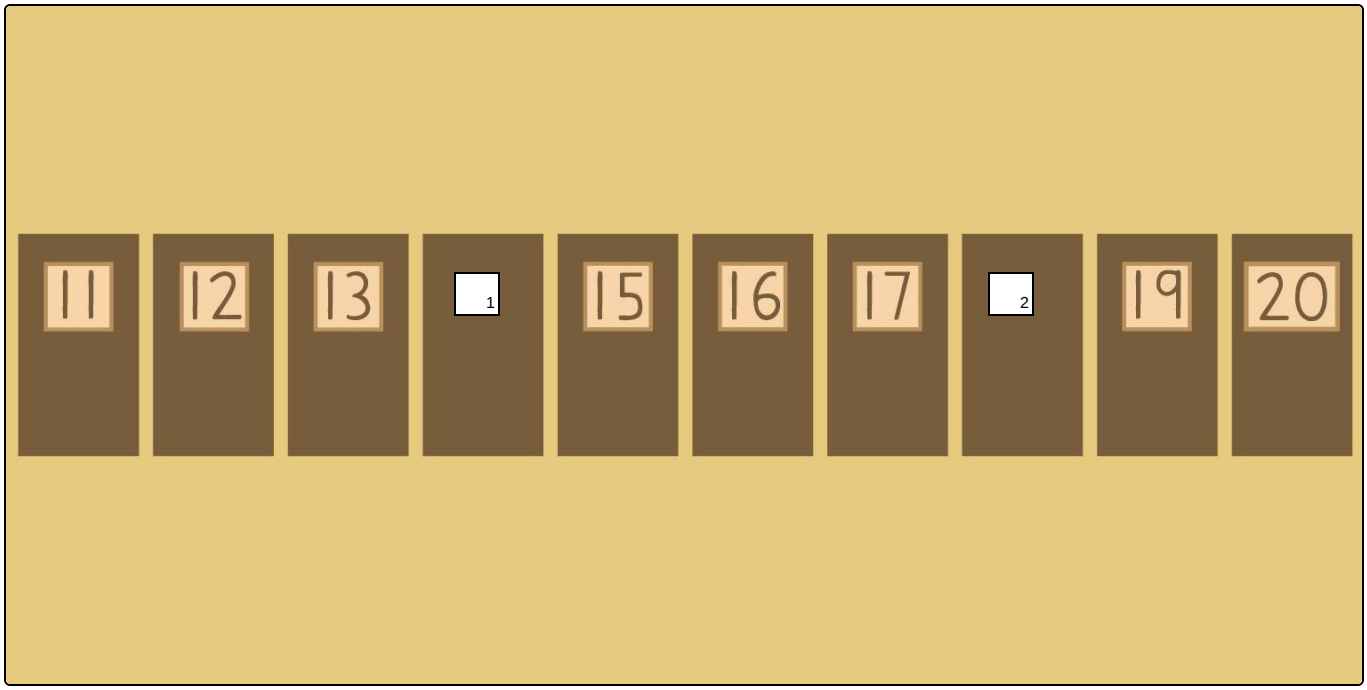

Put the correct numbers back on the doors.

The buffalo has stomped around and knocked more numbers off the doors.

Can you figure out which numbers are missing?

8 16 4 14 18

© 2022 sofatutor GmbH, Berlin, Germany. All rights reserved. V25435 | E55328

sofatutor.com

Our hints for the tasks

1 from 6

Which numbers have fallen off the doors?

1. Hint

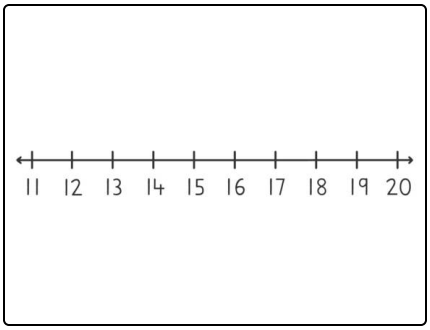

Look at this number line that goes from 10-20. Can you find where the missing numbers are from the doors?

2. Hint

The first missing door number comes after 13. What comes after 13 when you are counting up to 20?

3. Hint

The second door number that is missing comes after 17. What comes after 17 when you are counting up to 20?

© 2022 sofatutor GmbH, Berlin, Germany. All rights reserved. V25435

Solutions and solution approaches for the tasks

1
from 6

Which numbers have fallen off the doors?

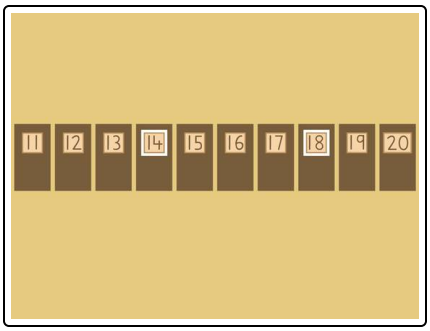

Answer key: 1: 14 // 2: 18

The missing door numbers were **14** and **18**.

© 2022 sofatutor GmbH, Berlin, Germany. All rights reserved. V25435