Worksheets to print out from sofatutor.com

Using Place Value to Add

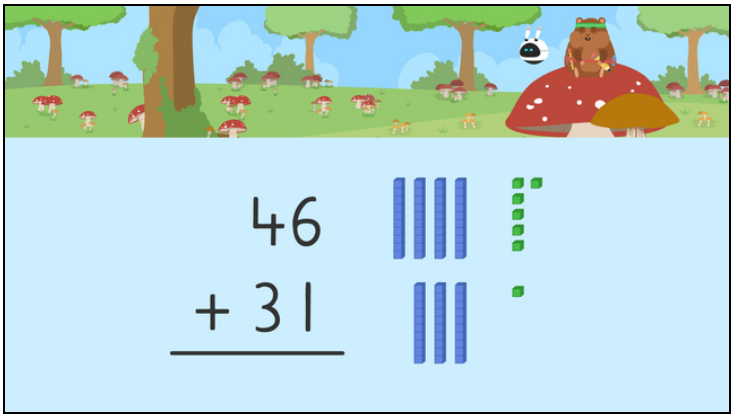

1. **How many trees did Mr. Squeaks and Imani see?**
2. How many birds did Mr. Squeaks and Imani see?
3. Can you match the base ten blocks to the number sentence?
4. Solve the addition expressions.
5. Which addition problems have the same answer?
6. What has Mr. Squeaks seen today?

\+ with many hints, answer keys, and solution approaches for all tasks

The complete package, **including all tasks, hints, solutions, and solution approaches**, is available to all subscribers of sofatutor.com

© 2022 sofatutor GmbH, Berlin, Germany. All rights reserved. V25059

How many trees did Mr. Squeaks and Imani see?

Select the correct answer.

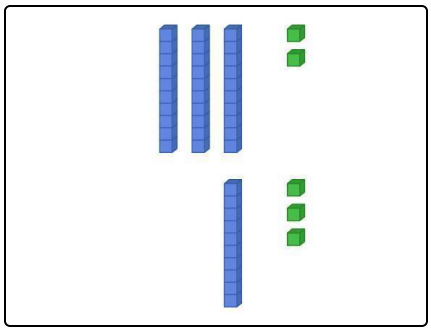

Mr. Squeaks and Imani saw **32** apple trees. They also saw **13** plum trees. How many trees did they see altogether?

- [ ] A 45
- [ ] B 42
- [ ] C 405
- [ ] D 43

© 2022 sofatutor GmbH, Berlin, Germany. All rights reserved. V25059 | E55257

sofatutor.com

Our hints for the tasks

1 from 6

How many trees did Mr. Squeaks and Imani see?

1. Hint

How many ones are there altogether?

2. Hint

How many tens are there altogether?

3. Hint

There are four tens or 40 and then five ones so what is **40 + 5**?

© 2022 sofatutor GmbH, Berlin, Germany. All rights reserved. V25059

Solutions and solution approaches for the tasks

1 from 6

How many trees did Mr. Squeaks and Imani see?

Answer key: A

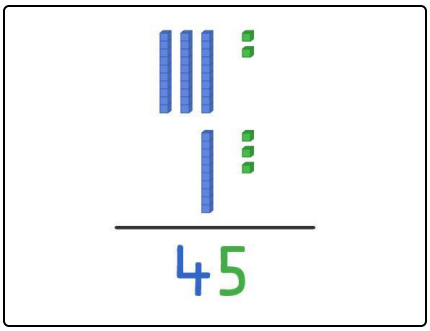

Mr. Squeaks and Imani saw **45** trees.

- If we add three tens from 32 and one ten from 13 we get four tens or **40**.
- We then add two ones from 32 and three ones from 13 to make five ones or **5**.
- 40 + 5 = **45**.

© 2022 sofatutor GmbH, Berlin, Germany. All rights reserved. V25059