Worksheets to print out from sofatutor.com

Comparing Data in a Bar Graph

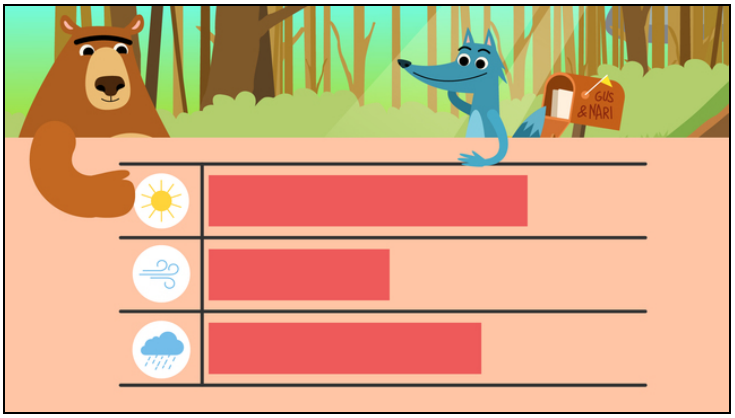

1. **Which was the most popular fruit?**
2. Can you highlight the bar graph?
3. What has the weather been like?
4. Can you sort the data?
5. Which charts represent the same data?

\+ with many hints, answer keys, and solution approaches for all tasks

The complete package, **including all tasks, hints, solutions, and solution approaches**, is available to all subscribers of sofatutor.com

© 2022 sofatutor GmbH, Berlin, Germany. All rights reserved. V25203

Which was the most popular fruit?

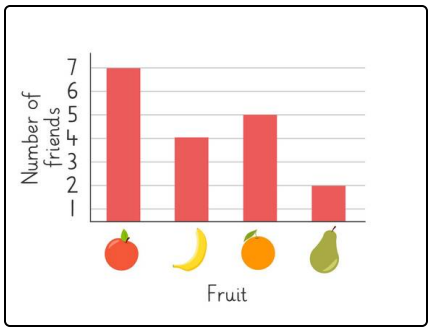

Select the fruit that was chosen the **most**.

Nari and Gus have been asking their friends what their favorite fruits are.

Can you select the **most popular** fruit below.

A

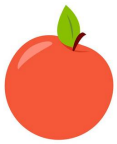

apple

B

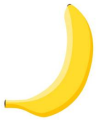

banana

C

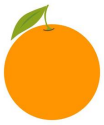

orange

D

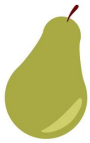

pear

© 2022 sofatutor GmbH, Berlin, Germany. All rights reserved. V25203 | E55200

sofatutor.com

Our hints for the tasks

1 from 5

Which was the most popular fruit?

1. Hint

Most popular means the option that was chosen the **most** times.

2. Hint

Which bar is the tallest? This is the most popular choice.

© 2022 sofatutor GmbH, Berlin, Germany. All rights reserved. V25203

Solutions and solution approaches for the tasks

1 from 5

Which was the most popular fruit?

Answer key: A

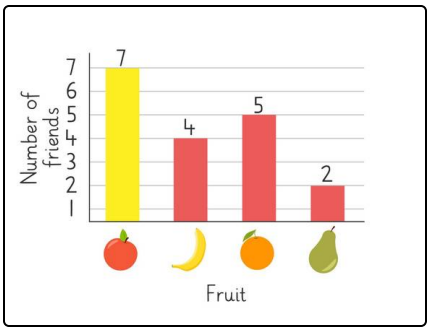

Apple was the **most popular** choice.

7 friends chose apple as their favorite fruit compared to 4 for banana, 5 for orange and 2 for pear. This means that **more** friends chose apple making it the most popular choice.

© 2022 sofatutor GmbH, Berlin, Germany. All rights reserved. V25203