Worksheets to print out from sofatutor.com

Millimeters, Centimeters, Meters and Kilometers

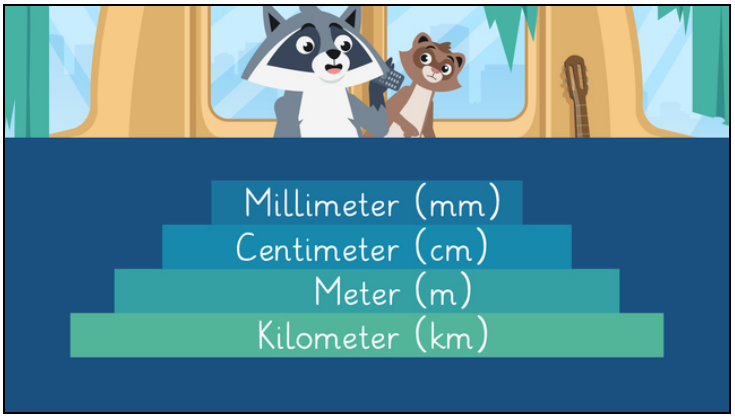

1. **Which units would measure each object?**
2. **Abbreviating units of measure.**
3. **Ordering metric units.**
4. **Estimate the length of the objects.**
5. **Complete the sentences about metric units.**
6. **Convert the metric units of measurement.**

\+ **with many hints, answer keys, and solution approaches for all tasks**

The complete package, **including all tasks, hints, solutions, and solution approaches**, is available to all subscribers of sofatutor.com

© 2022 sofatutor GmbH, Berlin, Germany. All rights reserved. V25454

Which units would measure each object?

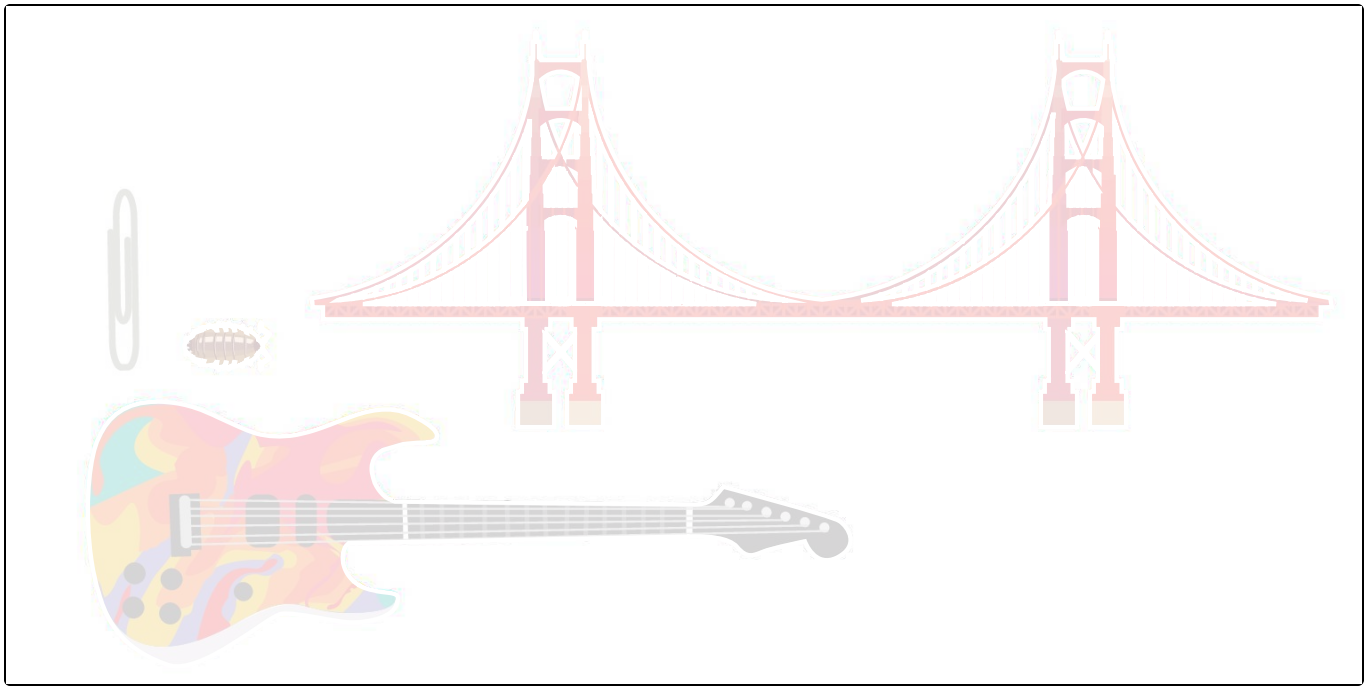

Highlight the objects with the appropriate colors. Use different colors.

Highlight using the following colors:

- **millimeters** (mm) in **yellow**
- **centimeters** (cm) in **green**
- **meters** (m) in blue
- **kilometers** (km) in **violet**

millimeters centimeters meters kilometers

© 2022 sofatutor GmbH, Berlin, Germany. All rights reserved. V25454 | E54488

sofatutor.com

Our hints for the tasks

1 from 6

Which units would measure each object?

1. Hint

Smaller objects should be measured using smaller units of measurement.

2. Hint

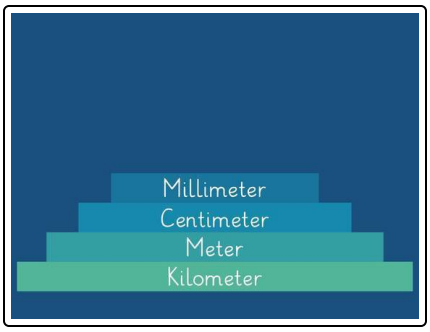

Use this comparison chart to help you decide on the units used to measure each item.

© 2022 sofatutor GmbH, Berlin, Germany. All rights reserved. V25454

Solutions and solution approaches for the tasks

1 from 6

Which units would measure each object?

millimeters centimeters meters kilometers

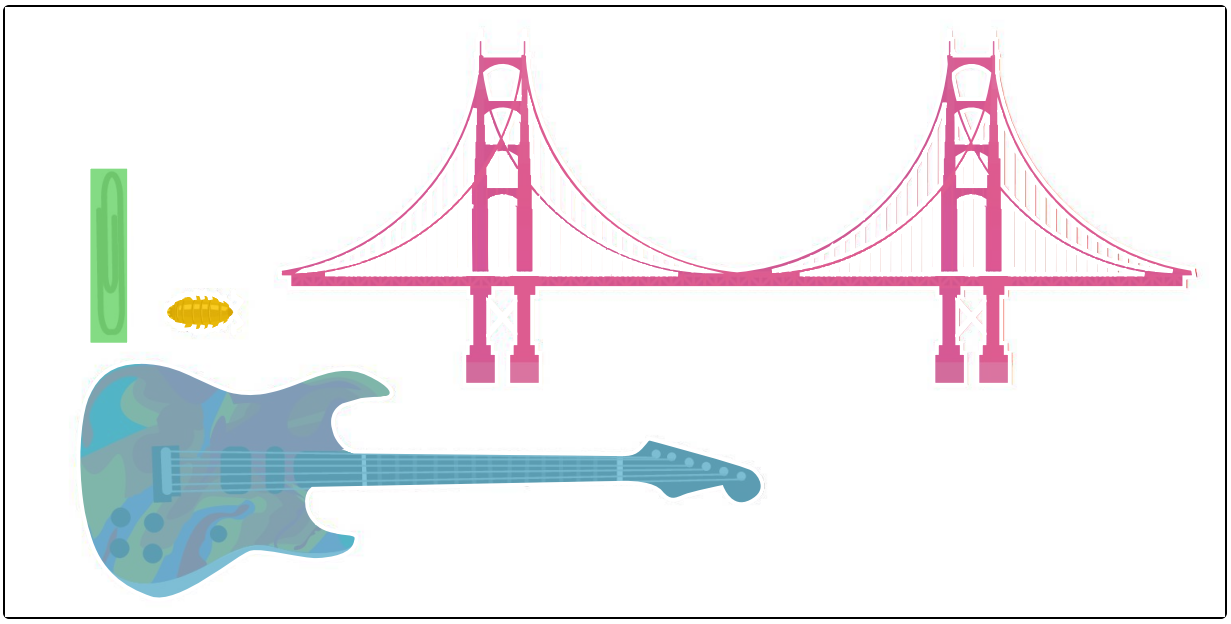

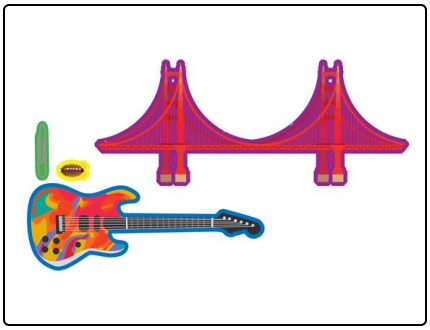

The items would be measured using the following units:

- the beetle: yellow (millimeters)
- the paperclip: yellow (centimeters)
- the guitar: blue (meters)
- the bridge: violet (kilometers)

© 2022 sofatutor GmbH, Berlin, Germany. All rights reserved. V25454