Worksheets to print out from sofatutor.com

Using Make Ten to Add

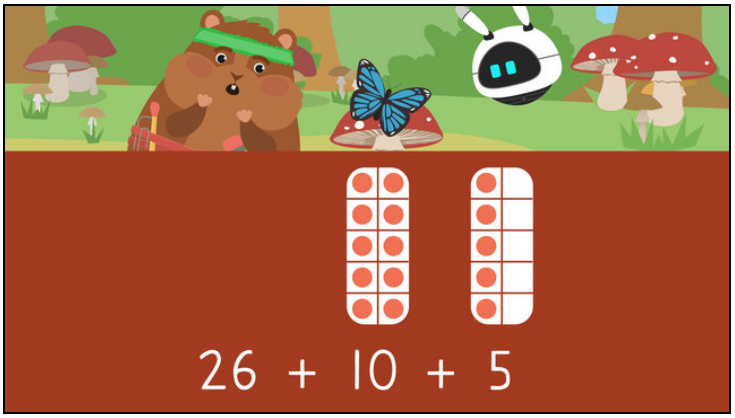

1. **How much in total?**
2. How do you use make ten to add?
3. Select the correct make tens equation.
4. Match the pairs.
5. Show the steps.
6. Add the numbers.

\+ with many hints, answer keys, and solution approaches for all tasks

The complete package, **including all tasks, hints, solutions, and solution approaches**, is available to all subscribers of sofatutor.com

© 2022 sofatutor GmbH, Berlin, Germany. All rights reserved. V25508

How much in total?

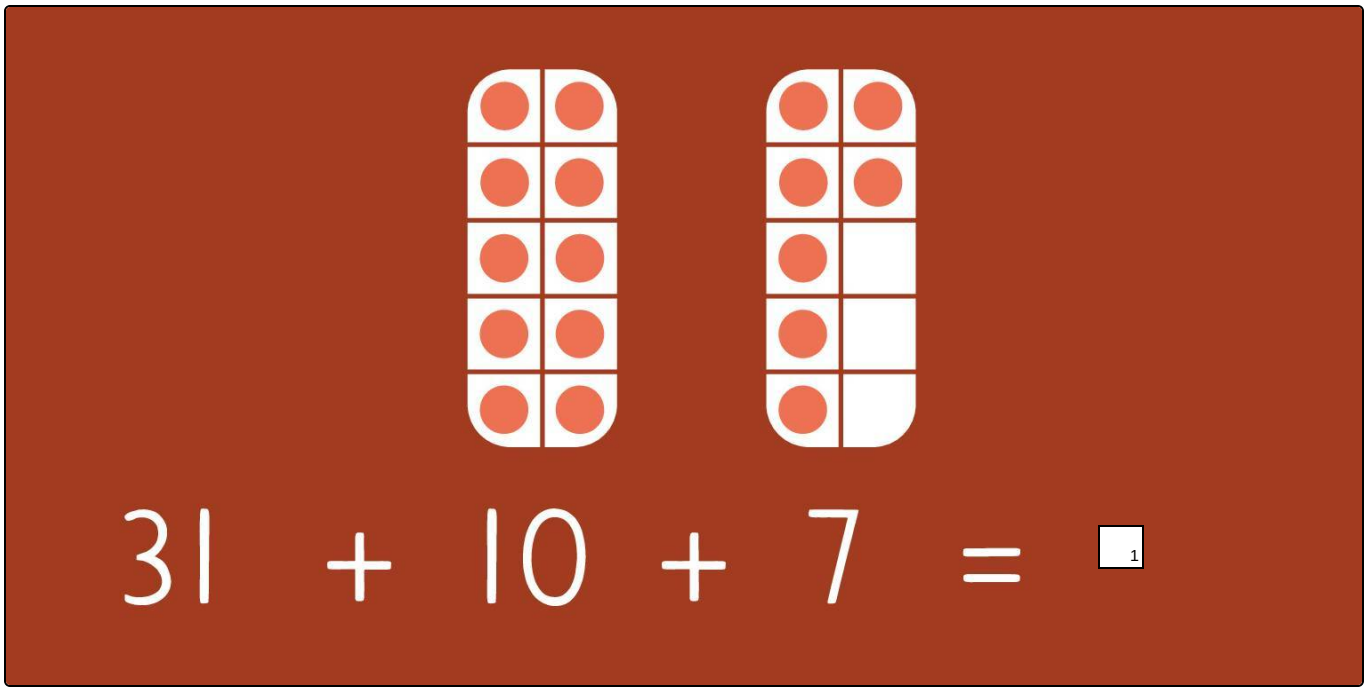

Add the two numbers together using make 10.

Imani and Mr. Squeaks are adding 31 + 17. They have already broken the smaller addend (17) into tens (1 ten and 7 ones). Add the numbers together to solve the problem.

41 | 38 | 48 | 58

© 2022 sofatutor GmbH, Berlin, Germany. All rights reserved. V25508 | E54993

sofatutor.com

Our hints for the tasks

1 from 6

How much in total?

1. Hint

Start by adding the 10 to the larger addend. Then add on the ones.

2. Hint

Start with 31, and add on using the dots in the ten frame.

© 2022 sofatutor GmbH, Berlin, Germany. All rights reserved. V25508

Solutions and solution approaches for the tasks

1 from 6

How much in total?

Answer key: 48

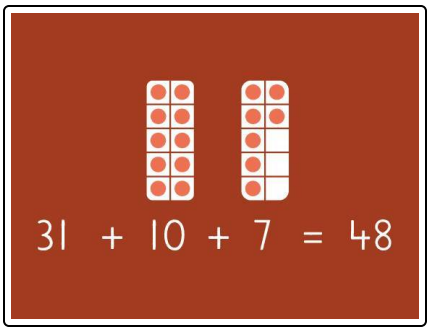

By using make ten, we can add the numbers together.

31 + 10 + 7.

First, add the 31 + 10. 31 + 10 = **41**.

Next, add the one place. 41 + 7 = **48**.

The answer is **48**.

© 2022 sofatutor GmbH, Berlin, Germany. All rights reserved. V25508