Worksheets to print out from sofatutor.com

Adding with Objects

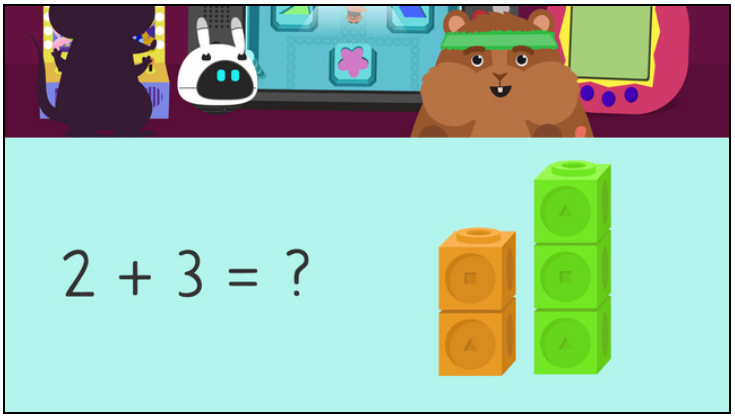

1. **Add the number of prizes together.**
2. What does adding mean?
3. What is 4 + 3?
4. Count the math cubes, then complete the equation.
5. How many tickets are there in total?
6. Which picture represents 5 + 3?

\+ with many hints, answer keys, and solution approaches for all tasks

The complete package, **including all tasks, hints, solutions, and solution approaches**, is available to all subscribers of sofatutor.com

© 2022 sofatutor GmbH, Berlin, Germany. All rights reserved. V25787

Add the number of prizes together.

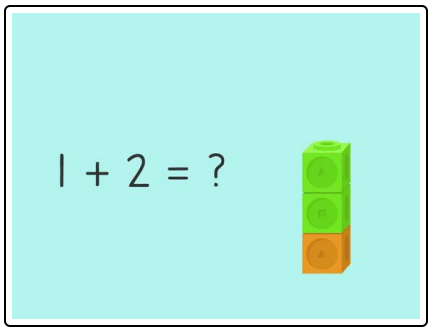

Count the math cubes to solve how many prizes Mr. Squeaks and Imani have in all.

Imani got 1 prize. Mr. Squeaks got 2 prizes. If we add 1 plus 2 together, how many prizes will they have in all?

- [ ] A. 4
- [ ] B. 2
- [ ] C. 5
- [ ] D. 3

© 2022 sofatutor GmbH, Berlin, Germany. All rights reserved. V25787 | E54003

Our hints for the tasks

1 from 6

Add the number of prizes together.

1. Hint

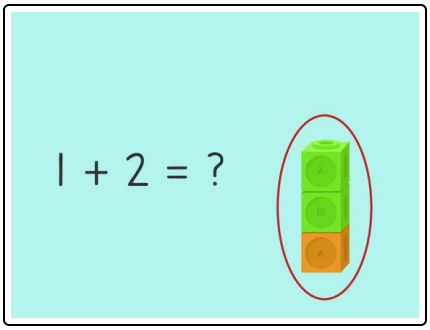

Remember, add the math cubes to find the total.

© 2022 sofatutor GmbH, Berlin, Germany. All rights reserved. V25787

Solutions and solution approaches for the tasks

1
from 6

Add the number of prizes together.

Answer key: D

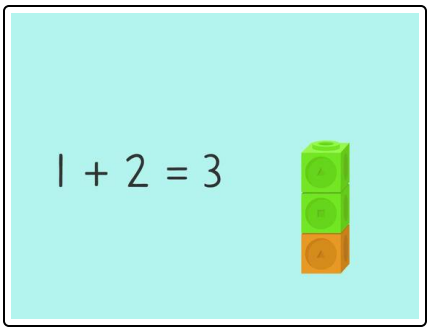

1 + 2 = 3. They have **3** prizes in all.

© 2022 sofatutor GmbH, Berlin, Germany. All rights reserved. V25787