Worksheets to print out from sofatutor.com

What are Quadrilaterals?

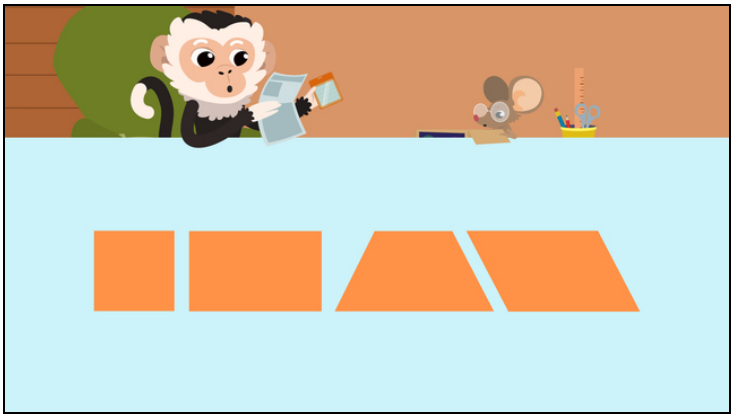

1. **Determine if the shapes are quadrilaterals or not.**
2. What are the defining attributes of a quadrilateral?
3. Which of the following is a quadrilateral?
4. Which of the following is NOT an attribute of a quadrilateral?
5. Determine which shapes are quadrilaterals.
6. Name the quadrilaterals.

\+ with many hints, answer keys, and solution approaches for all tasks

The complete package, **including all tasks, hints, solutions, and solution approaches**, is available to all subscribers of sofatutor.com

© 2023 sofatutor GmbH, Berlin, Germany. All rights reserved. V25391

Determine if the shapes are quadrilaterals or not.

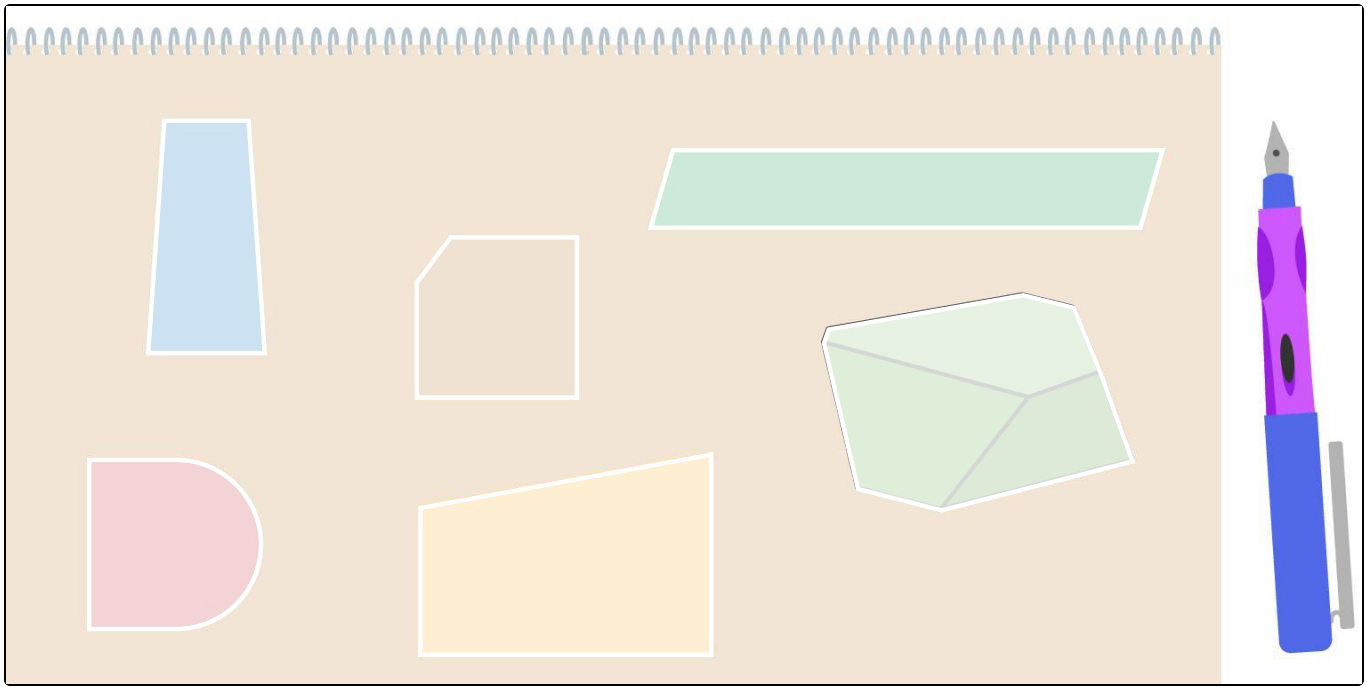

Highlight the shapes that are quadrilaterals.

Nico and Nia got more shapes at the store. They need to make sure the quadrilaterals get extra sticky tacks! Can you help them find the quadrilaterals?

Quadrilateral

© 2023 sofatutor GmbH, Berlin, Germany. All rights reserved. V25391 | E53747

Our hints for the tasks

1 from 6

Determine if the shapes are quadrilaterals or not.

1. Hint

How many sides does the shape have?

2. Hint

Are those sides straight or curved?

3. Hint

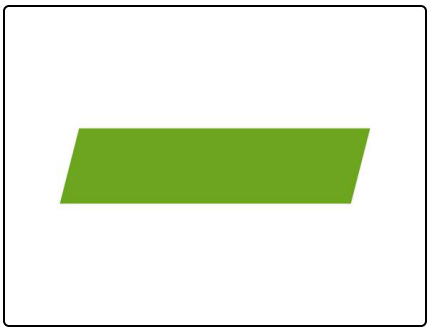

This is an example of a quadrilateral.

© 2023 sofatutor GmbH, Berlin, Germany. All rights reserved. V25391

Solutions and solution approaches for the tasks

1 from 6

Determine if the shapes are quadrilaterals or not.

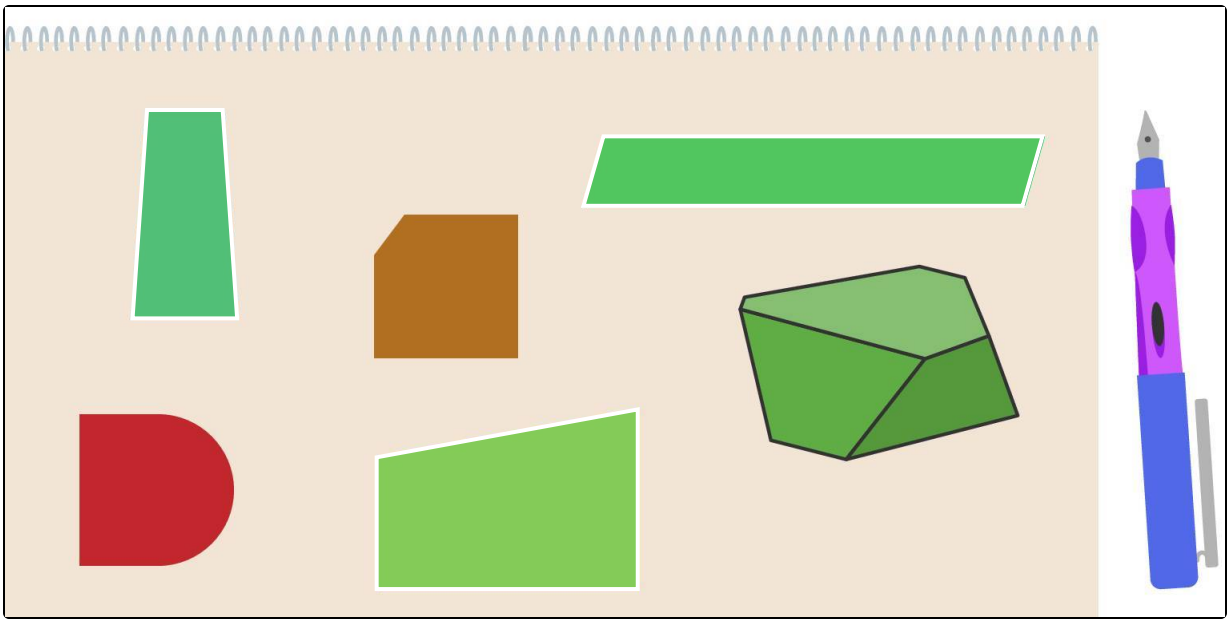

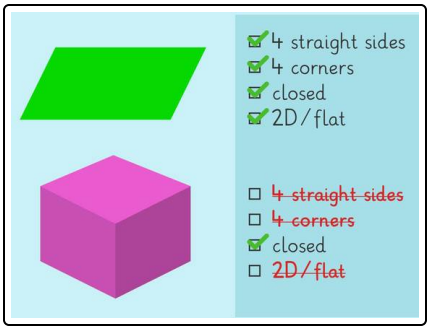

Quadrilateral

Quadrilaterals:

- 4 straight sides
- 4 corners
- closed
- 2D or flat

Shapes are not quadrilaterals if:

- More than 4 sides
- More than 4 corners or no corners

- Open
- Are 3D

© 2023 sofatutor GmbH, Berlin, Germany. All rights reserved. V25391