Worksheets to print out from sofatutor.com

Comparing Numbers Up to 100

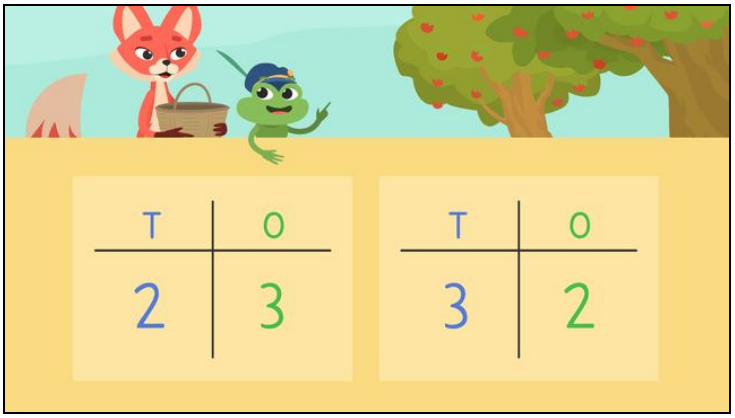

1 **Greater than or less than?**

2 **Which base ten blocks show the correct number of apples Henry counted in his tree?**

3 **Comparing numbers with base ten blocks.**

4 **Who collected the most apples?**

5 **Comparing numbers.**

6 **Put the numbers in order from least to greatest.**

\+ **with many hints, answer keys, and solution approaches for all tasks**

The complete package, **including all tasks, hints, solutions, and solution approaches**, is available to all subscribers of sofatutor.com

© 2023 sofatutor GmbH, Berlin, Germany. All rights reserved. V25201

Greater than or less than?

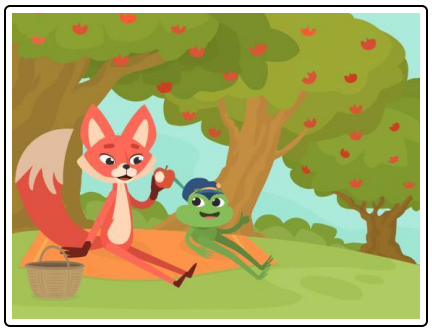

Assign each number to greater than 35 or less than 35.

Skylar and Henry picked apples for many days. They need help deciding if the number of apples they picked each day is greater than or less than 35.

1. 82
2. 60
3. 33
4. 15

A. Greater Than 35

B. Less than 35

© 2023 sofatutor GmbH, Berlin, Germany. All rights reserved. V25201 | E53562

sofatutor.com

Our hints for the tasks

1 from 6

Greater than or less than?

1. Hint

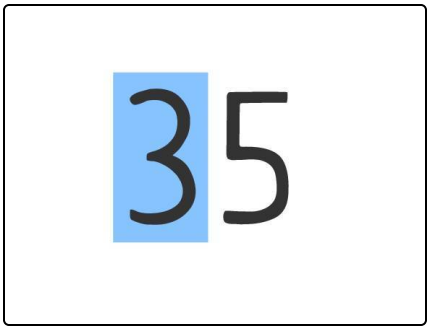

When comparing numbers, we start by looking at the tens place.
35 has a 3 in the tens place.
Is the number in the tens place greater than or less than 3?

2. Hint

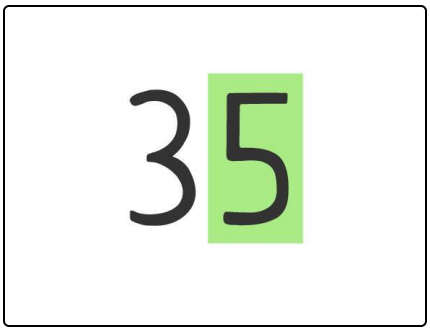

If the numbers in the tens place are the same, look in the ones place and compare.
35 has a 5 in the ones place.
Is the number in the ones place greater than or less than 5?

© 2023 sofatutor GmbH, Berlin, Germany. All rights reserved. V25201

Solutions and solution approaches for the tasks

1 from 6

Greater than or less than?

Answer key: A: 1, 2 // B: 3, 4

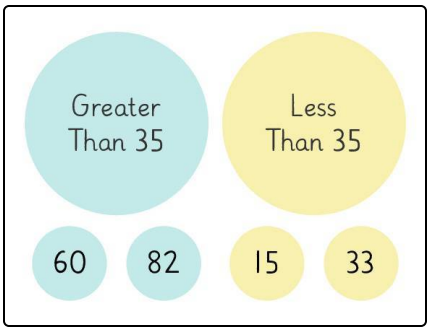

The number 35 has 3 tens and 5 ones. When comparing numbers, we start by looking at the tens place and seeing which one has more. Remember, we start with the tens place because it is the larger place value. When the numbers are the same in the tens place, then we need to look at the ones place to compare.
33: The number 33 is **less than** 35. It has 3 tens and 3 ones.
82: The number 82 is **greater than** 35. It has 8 tens and 2 ones.
15: The number 15 is **less than** 35. It has 1 ten and 5 ones.
60: The number 60 is **greater than** 35. It has 6 tens and 0 ones.

© 2023 sofatutor GmbH, Berlin, Germany. All rights reserved. V25201