Worksheets to print out from sofatutor.com

# Addition with Regrouping - Ten

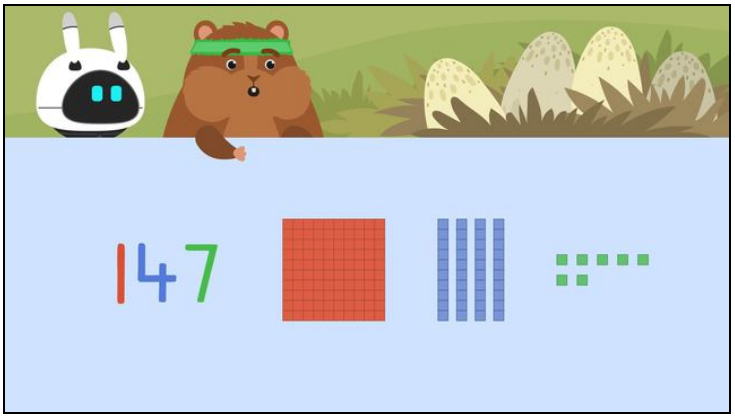


1. **How many dinosaur bones did Mr. Squeaks see?**
2. **Which number does each set of blocks represent?**
3. **How many teeth did Mr. Squeaks and Imani see?**
4. **Are these numbers correct?**
5. **How many leaves have the dinosaurs eaten?**
6. **Can you find the totals?**

\+ **with many hints, answer keys, and solution approaches for all tasks**

The complete package, **including all tasks, hints, solutions, and solution approaches**, is available to all subscribers of sofatutor.com


© 2022 sofatutor GmbH, Berlin, Germany. All rights reserved. V25014

# How many dinosaur bones did Mr. Squeaks see?

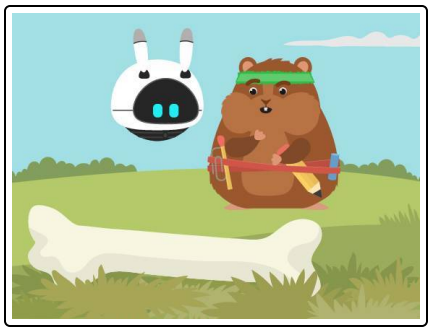

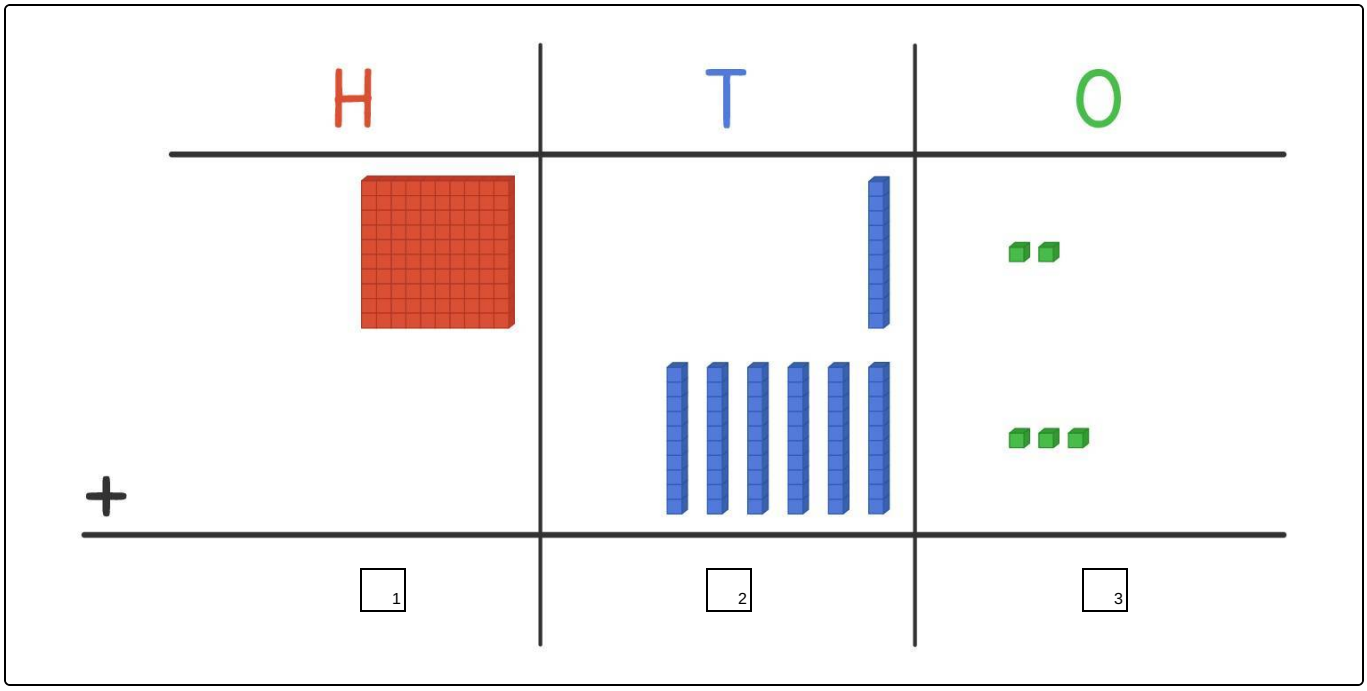

Add the blocks and place the totals correctly.

Mr. Squeaks has found some dinosaur bones!

In one location he saw **112** and in another he saw **63**. How many has he seen **altogether**?

3 2 6 1 7 5

© 2022 sofatutor GmbH, Berlin, Germany. All rights reserved. V25014 | E52381

sofatutor.com

# Our hints for the tasks

1 from 6

## How many dinosaur bones did Mr. Squeaks see?

### 1. Hint

Remember to start by adding the **ones**, then move to the **tens**, and then the **hundreds**.

### 2. Hint

Remember to check how many of each place value there are **altogether**, and place this number at the bottom.


© 2022 sofatutor GmbH, Berlin, Germany. All rights reserved. V25014

## Solutions and solution approaches for the tasks

1 from 6

# How many dinosaur bones did Mr. Squeaks see?

**Answer key:** 1: 1 // 2: 7 // 3: 5

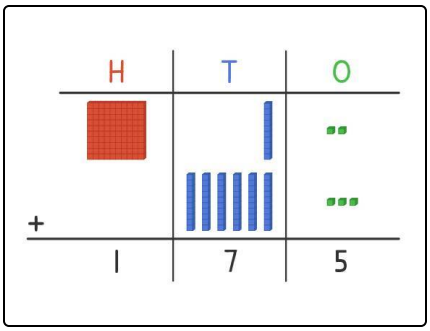


Mr. Squeaks saw **175** bones!

- 2 ones plus 3 ones equals **5 ones**
- 1 ten plus 6 tens equals **7 tens**
- 1 hundred plus 0 hundred equals **1 hundred**
- When we put these together, we get a total of **175**


© 2022 sofatutor GmbH, Berlin, Germany. All rights reserved. V25014