Worksheets to print out from sofatutor.com

Adding 2 Digit Numbers Using Standard Algorithm

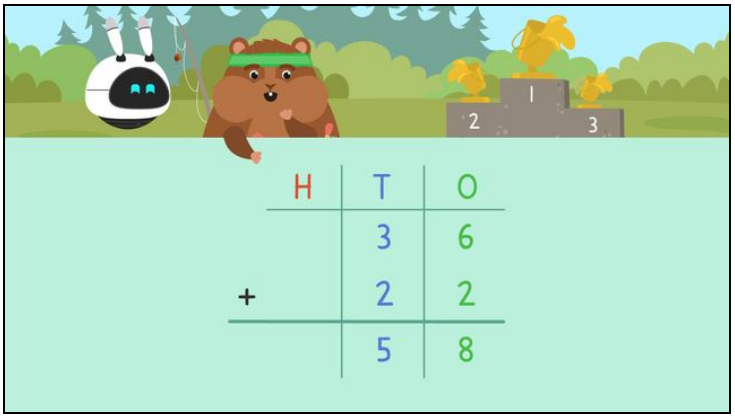

1. **Identify the place value of the numbers below.**
2. Calculate the answer.
3. Place the digits onto the grid.
4. Calculate the answers to the equations.
5. Match the question to the correct answer.
6. Calculate the answers to the equations.

\+ with many hints, answer keys, and solution approaches for all tasks

The complete package, **including all tasks, hints, solutions, and solution approaches**, is available to all subscribers of sofatutor.com

© 2021 sofatutor GmbH, Berlin, Germany. All rights reserved. V24875

Identify the place value of the numbers below.

Select the correct value of each number.

1 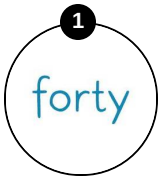

2 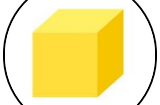

3 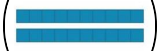

4 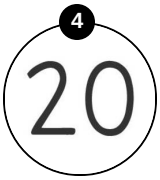

5 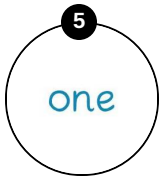

6 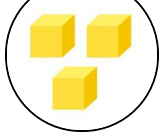

7 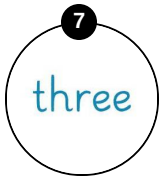

8 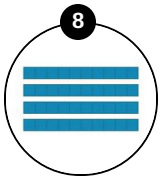

9 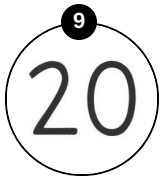

A 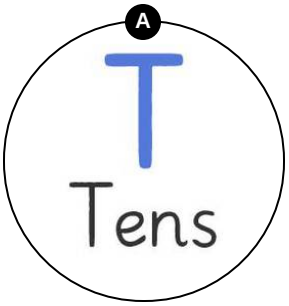

B 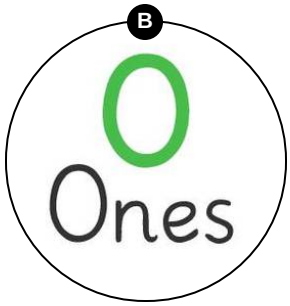

© 2021 sofatutor GmbH, Berlin, Germany. All rights reserved. V24875 | E51488

sofatutor.com

Our hints for the tasks

1 from 6

Identify the place value of the numbers below.

1. Hint

If the number has **two** digits and ends in a zero, it is a **ten**.

2. Hint

If it is a single digit, it is a **one**.

3. Hint

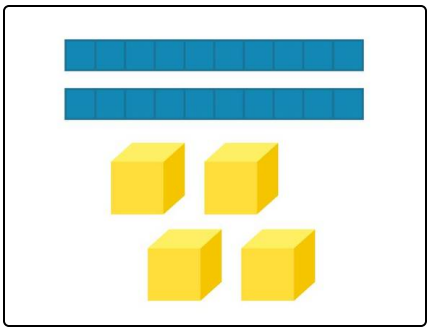

© 2021 sofatutor GmbH, Berlin, Germany. All rights reserved. V24875

Solutions and solution approaches for the tasks

1 from 6

Identify the place value of the numbers below.

Answer key: A: 1, 3, 4, 8, 9 // B: 2, 5, 6, 7

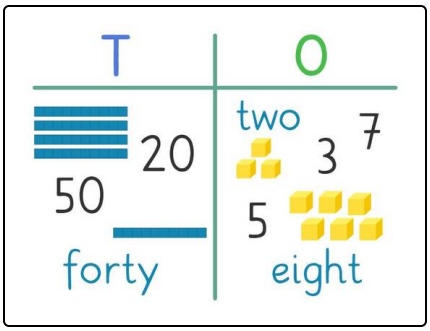

In this example, you can see how all the **one** numbers are in the **O** column. We have a mixture of words, numerals and Base 10 images.

In the **tens** column we have a mixture of words, numerals and base 10 images. They all show values of **ten**

© 2021 sofatutor GmbH, Berlin, Germany. All rights reserved. V24875