Worksheets to print out from sofatutor.com

Arrays of Multiplication

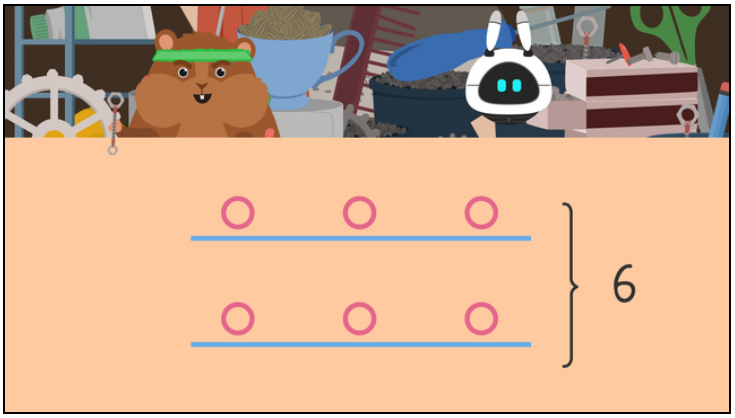

1. **Which array below shows the expression 4 x 6?**
2. Help Mr. Squeaks and Imani choose the best array container for the screws.
3. Can you find the rows and columns in this array?
4. Which expression does each array belong with?
5. What is the product of each expression?
6. Can you help decide if Mr. Squeaks made an array?

\+ with many hints, answer keys, and solution approaches for all tasks

The complete package, **including all tasks, hints, solutions, and solution approaches**, is available to all subscribers of sofatutor.com

© 2023 sofatutor GmbH, Berlin, Germany. All rights reserved. V24982

Which array below shows the expression 4 x 6?

Select the correct picture.

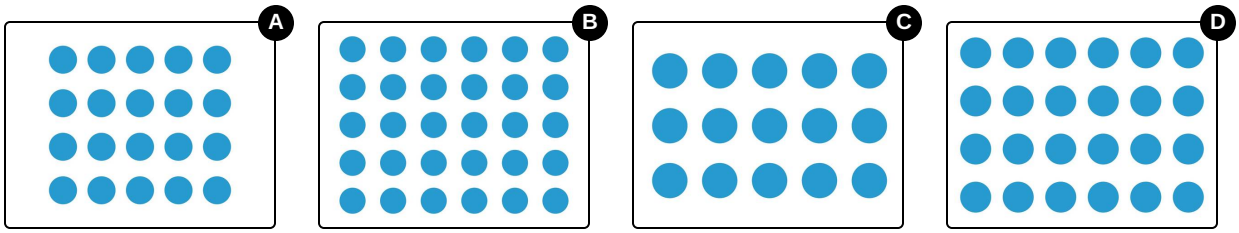

© 2023 sofatutor GmbH, Berlin, Germany. All rights reserved. V24982 | E51503

sofatutor.com

Our hints for the tasks

1 from 6

Which array below shows the expression 4 x 6?

1. Hint

In a multiplication expression:

The **first** factor tells us the number of **rows**.

The **second** factor tells the number of **columns**.

2. Hint

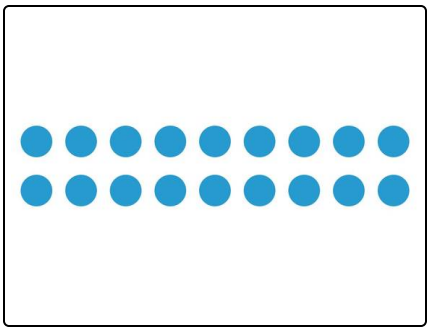

Here is an array representing the expression **2 x 12**.

© 2023 sofatutor GmbH, Berlin, Germany. All rights reserved. V24982

Solutions and solution approaches for the tasks

1 from 6

Which array below shows the expression 4 x 6?

Answer key: D

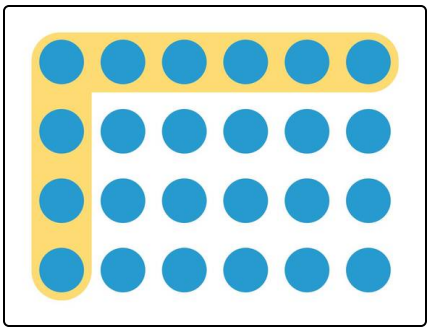

In this array, there are **4 rows** with **6 tiles** each. This array represents the expression **4 x 6**.

© 2023 sofatutor GmbH, Berlin, Germany. All rights reserved. V24982